Answer Sheet **Grade 2**

Maths

Topic: Numbers: Ten-frame

1. Draw the missing number of bottle tops and write the correct numeral.

a)

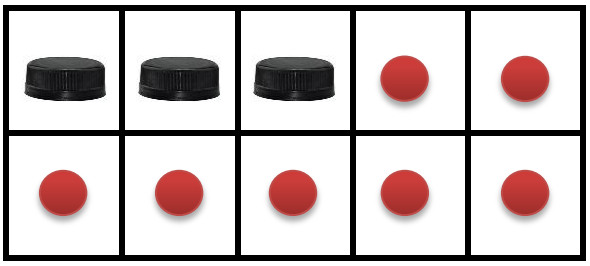

3 and 7 make 10

b)

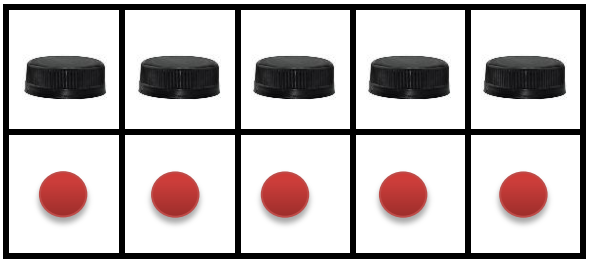

5 and 5 make 10

c)

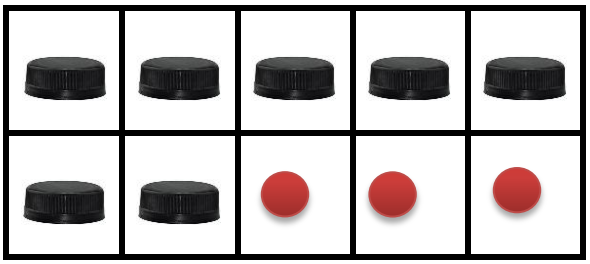

7 and 3 make 10

d)

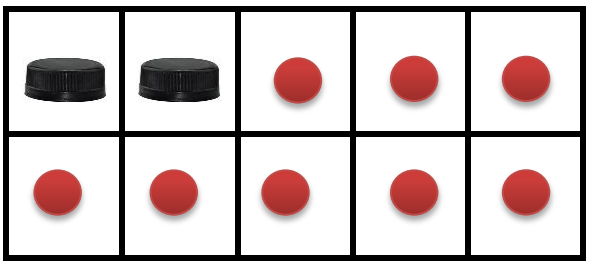

2 and 8 make 10

e)

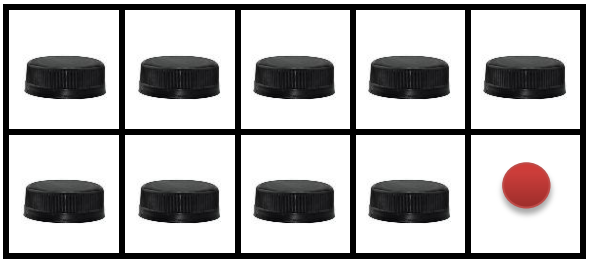

9 and 1 make 10

f)

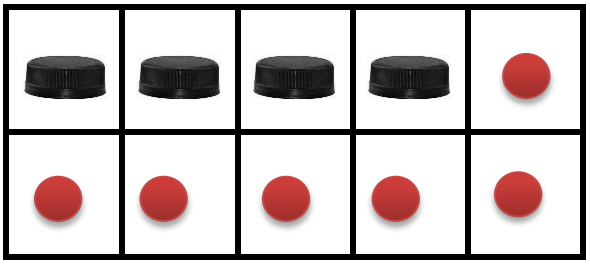

4 and 6 make 10

g)

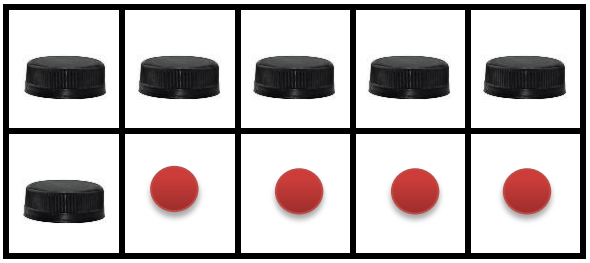

6 and 4 make 10

h)

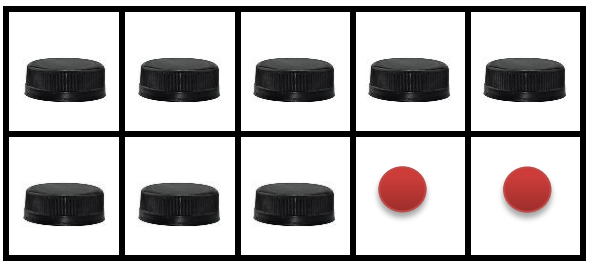

8 and 2 make 10

i)

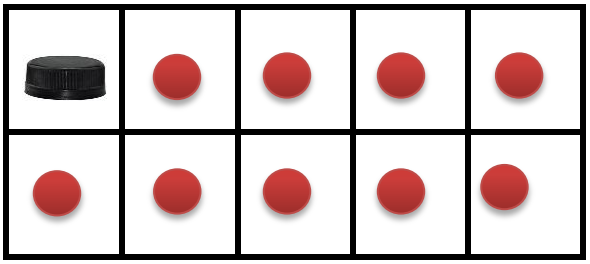

1 and 9 make 10

2.

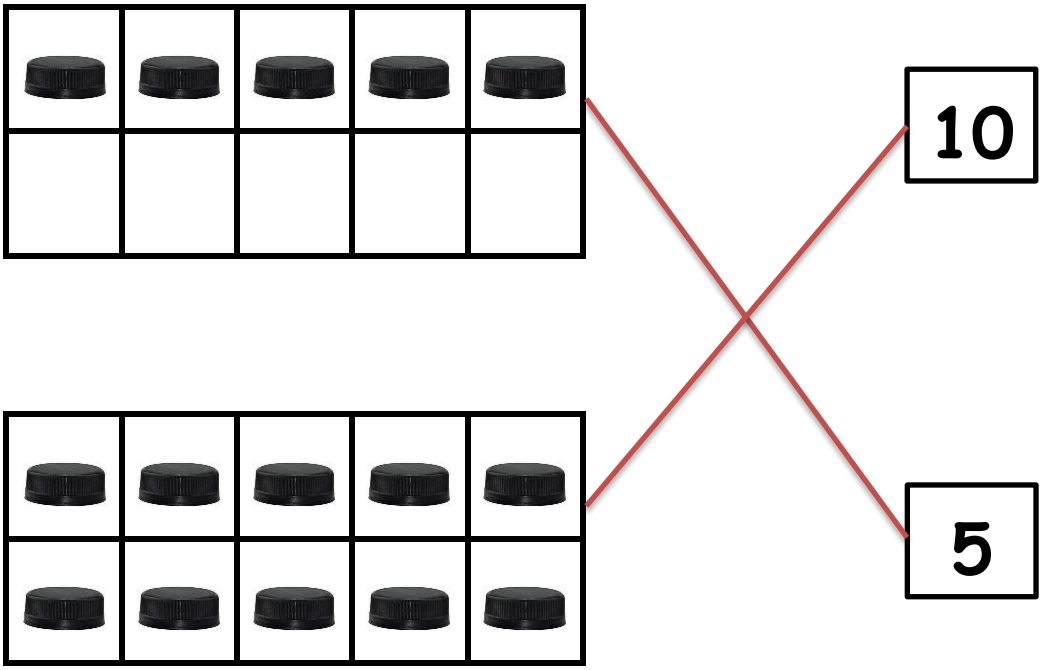

I count and I match.